NOME: _____ TURMA:_____

PROF: _____

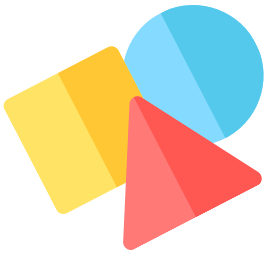

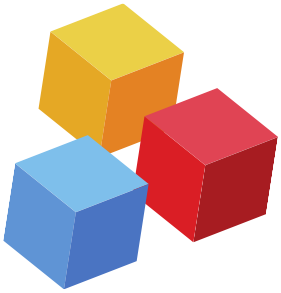

APOSTILA DAS FORMAS GEOMÉTRICAS

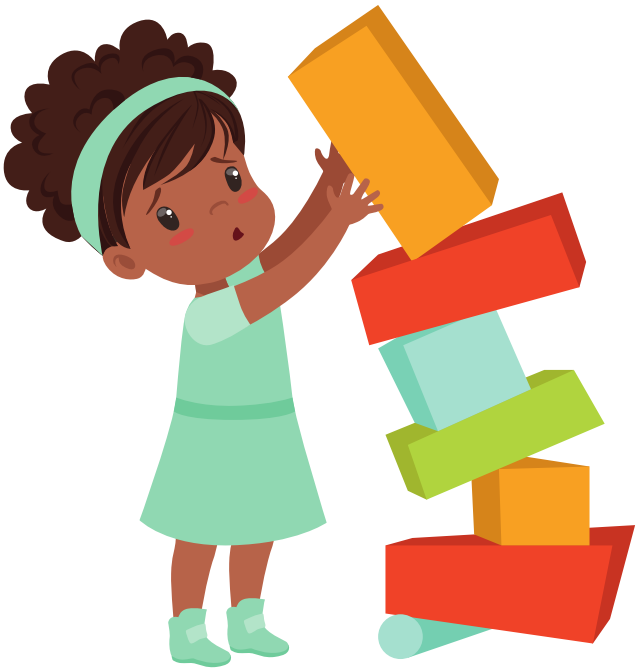

NOME: _____ TURMA:_____

PROF: _____

FORMAS GEOMÉTRICAS

PINTE O CÍRCULO EM QUE HÁ O NÚMERO DE LADOS DE CADA FIGURA GEOMÉTRICA:

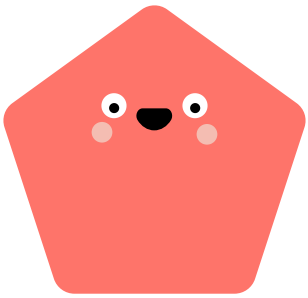

4 5 6

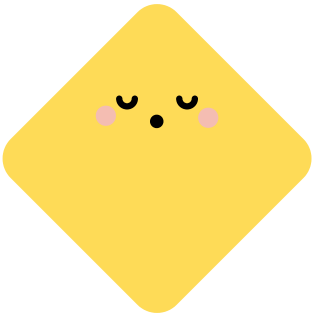

4 6 8

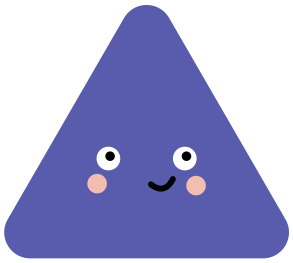

2 3 4

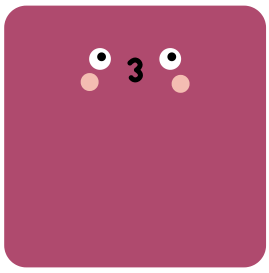

3 4 6

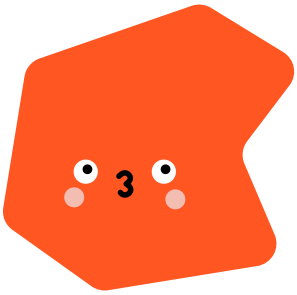

6 7 8

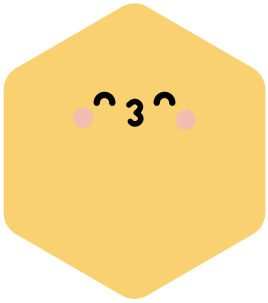

6 7 8

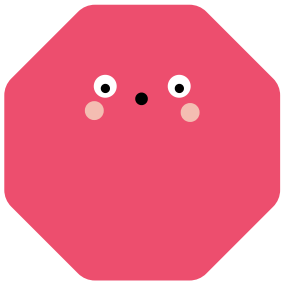

7 8 9

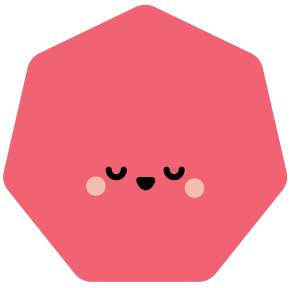

6 7 8

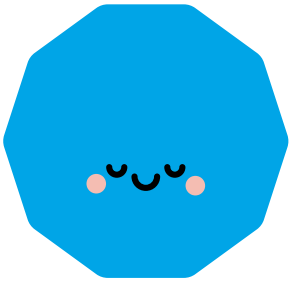

8 10 12

NOME: _____ TURMA:_____

PROF: _____

CONTE E PINTE

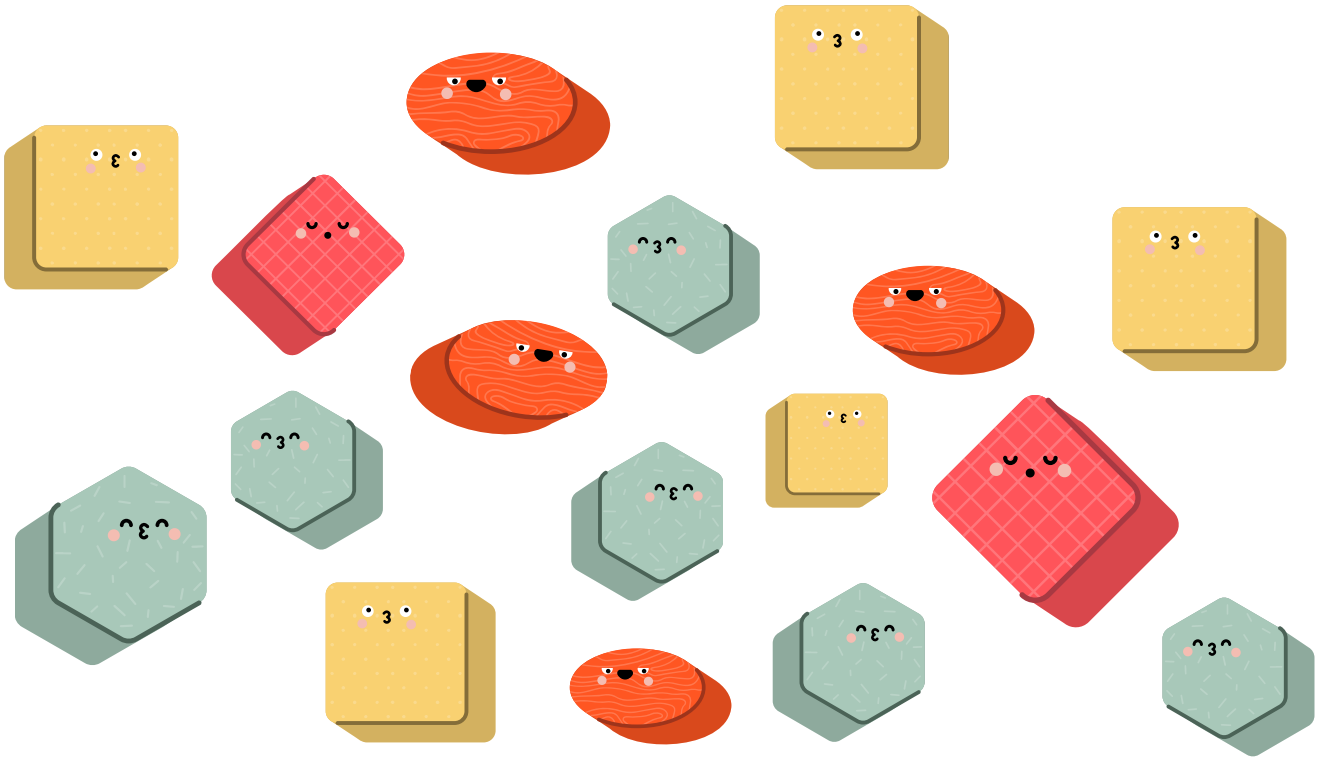

OBSERVE AS FIGURAS GEOMÉTRICAS E PINTE OS QUADRADINHOS DE ACORDO COM AS QUANTIDADES

QUADRADO							
HEXÁGONO							
OVAL							
LOSANGO							

NOME: _____ TURMA:_____

PROF: _____

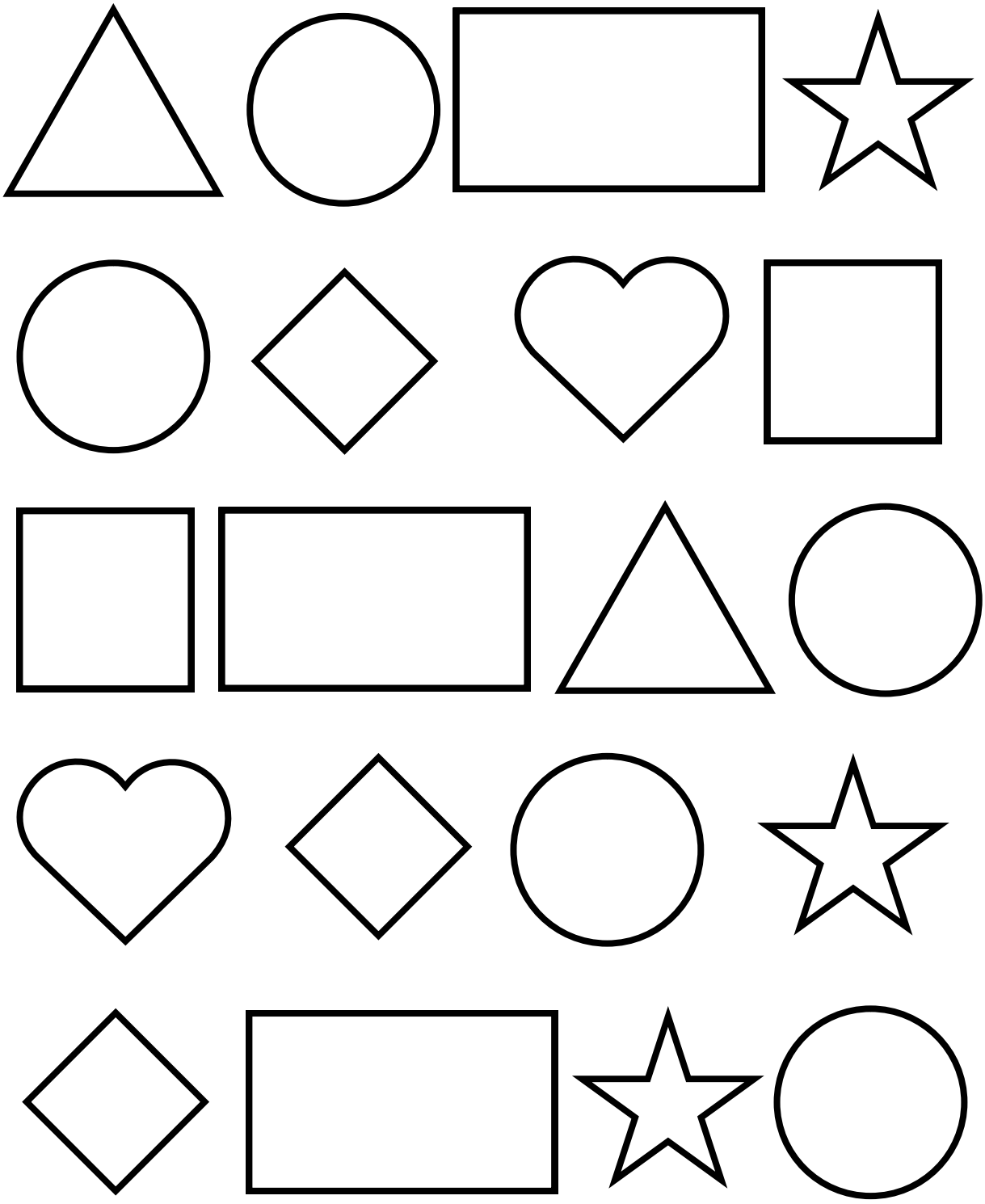

ENCONTRE OS CÍRCULOS E PINTE DE AMARELO:

NOME: _____ TURMA:_____

PROF: _____

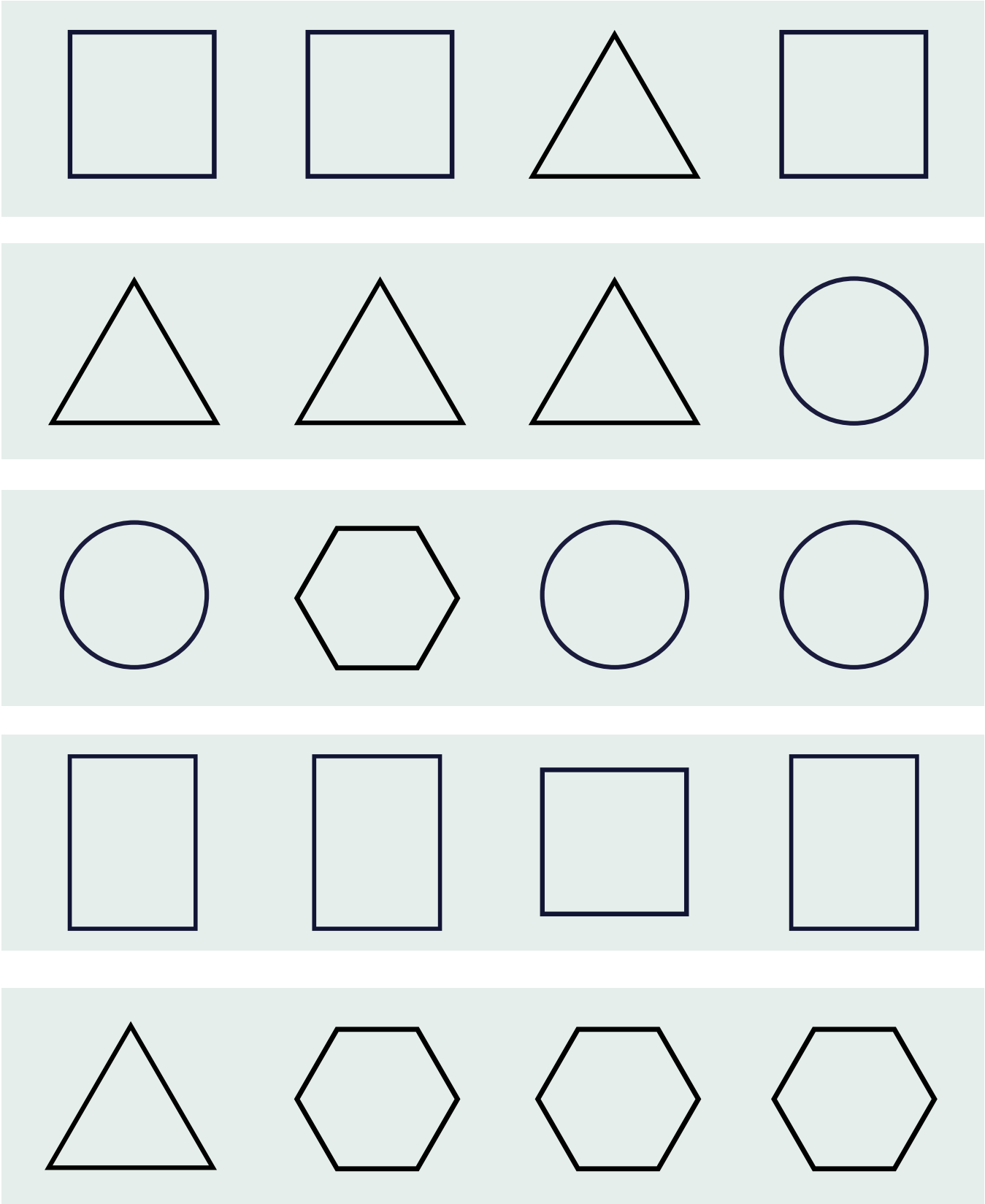

OBSERVE AS SEQUÊNCIAS E PINTE A FIGURA DIFERENTE:

NOME: _____ TURMA:_____

PROF: _____

RELACIONE AS FORMAS

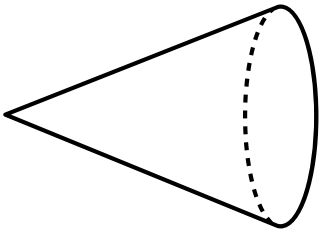

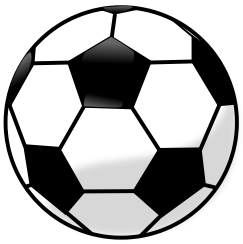

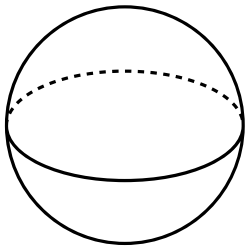

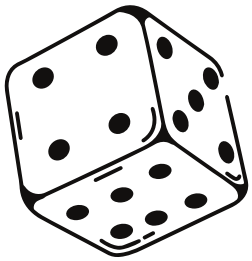

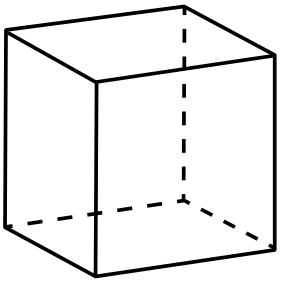

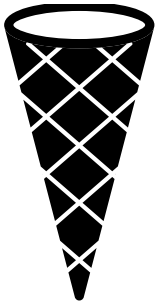

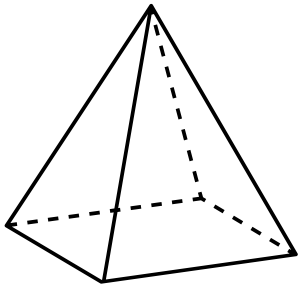

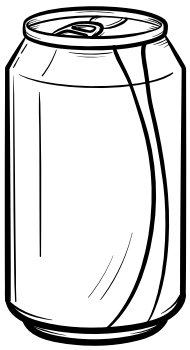

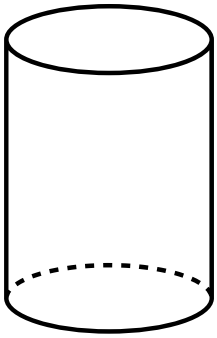

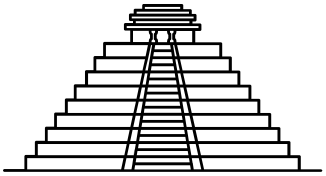

NOME: _____ TURMA:_____

PROF: _____

DESENHE AS FORMAS

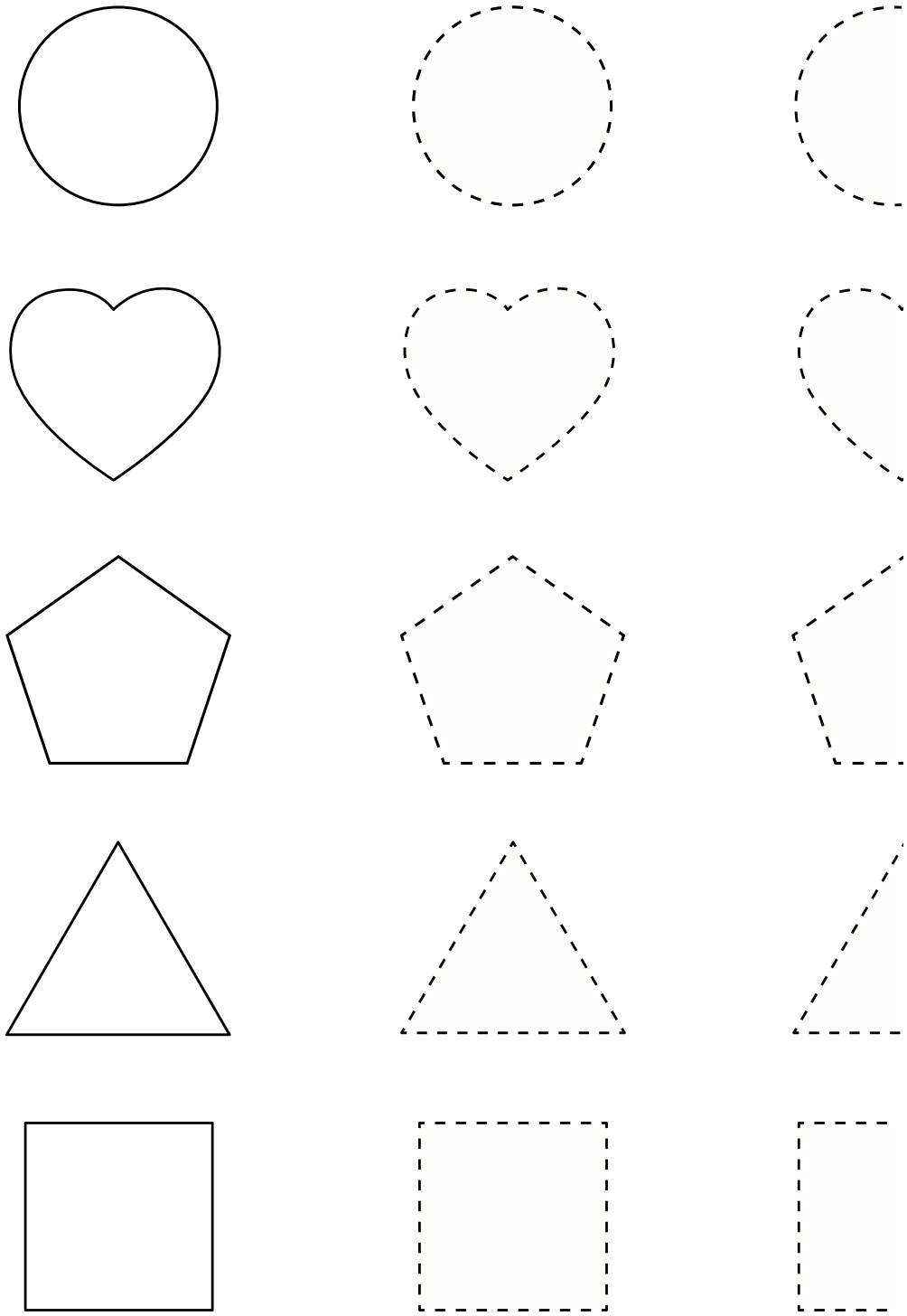

Continue desenhando as formas abaixo.

NOME: _____ TURMA:_____

PROF: _____

QUADRADO

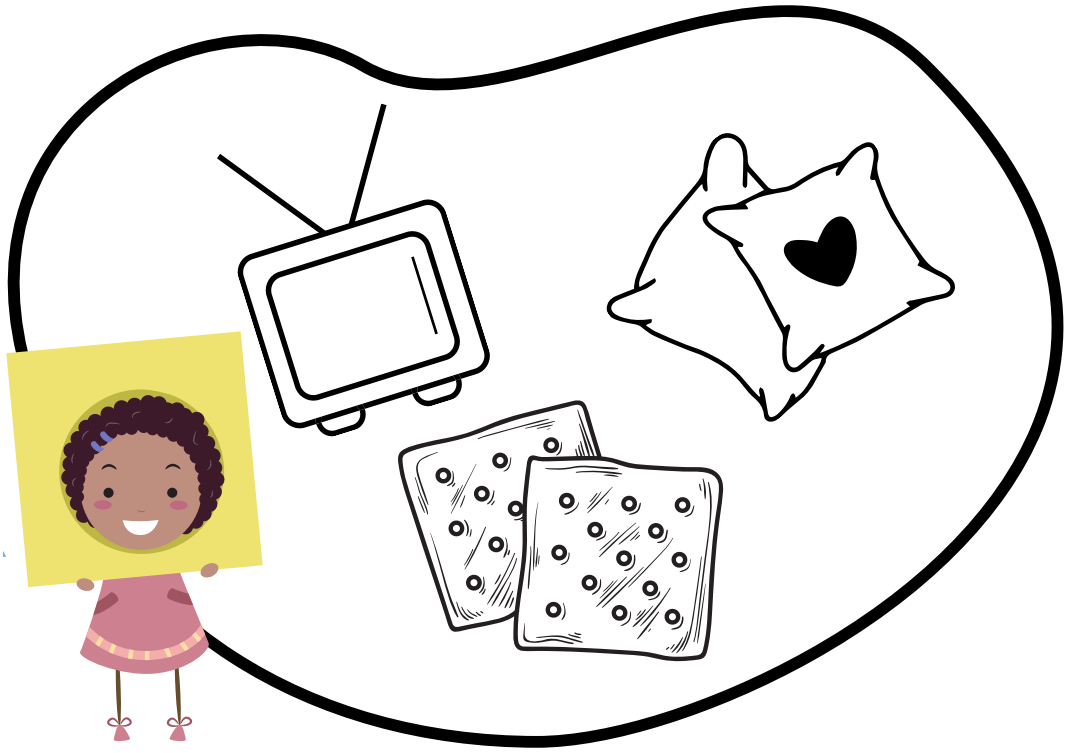

PINTE CUBRA DESENHE

NOME: _____ TURMA:_____

PROF: _____

PINTE O

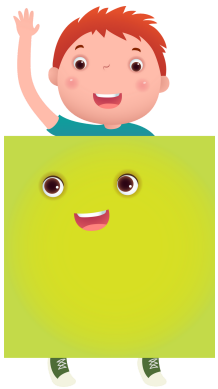

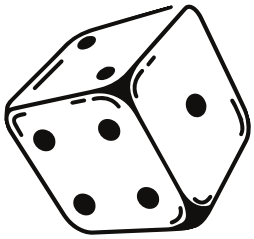

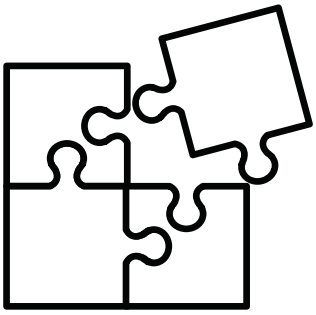

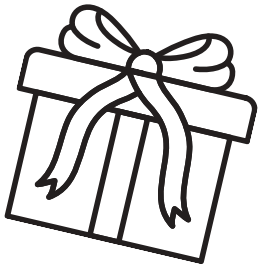

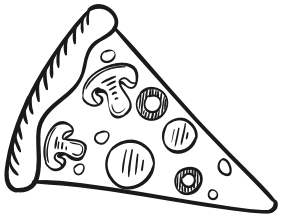

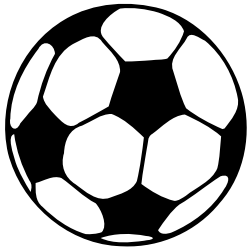

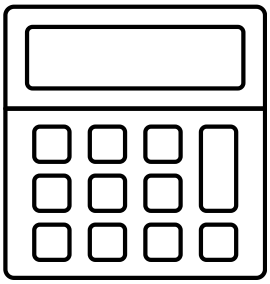

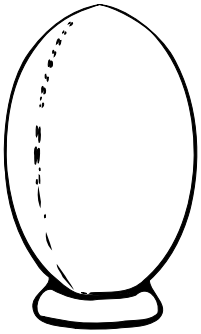

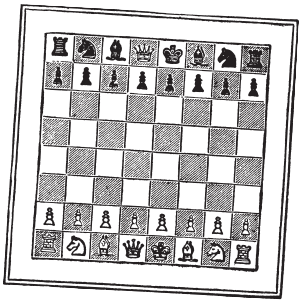

QUADRADO

NOME: _____ TURMA:_____

PROF: _____

TRIÂNGULO

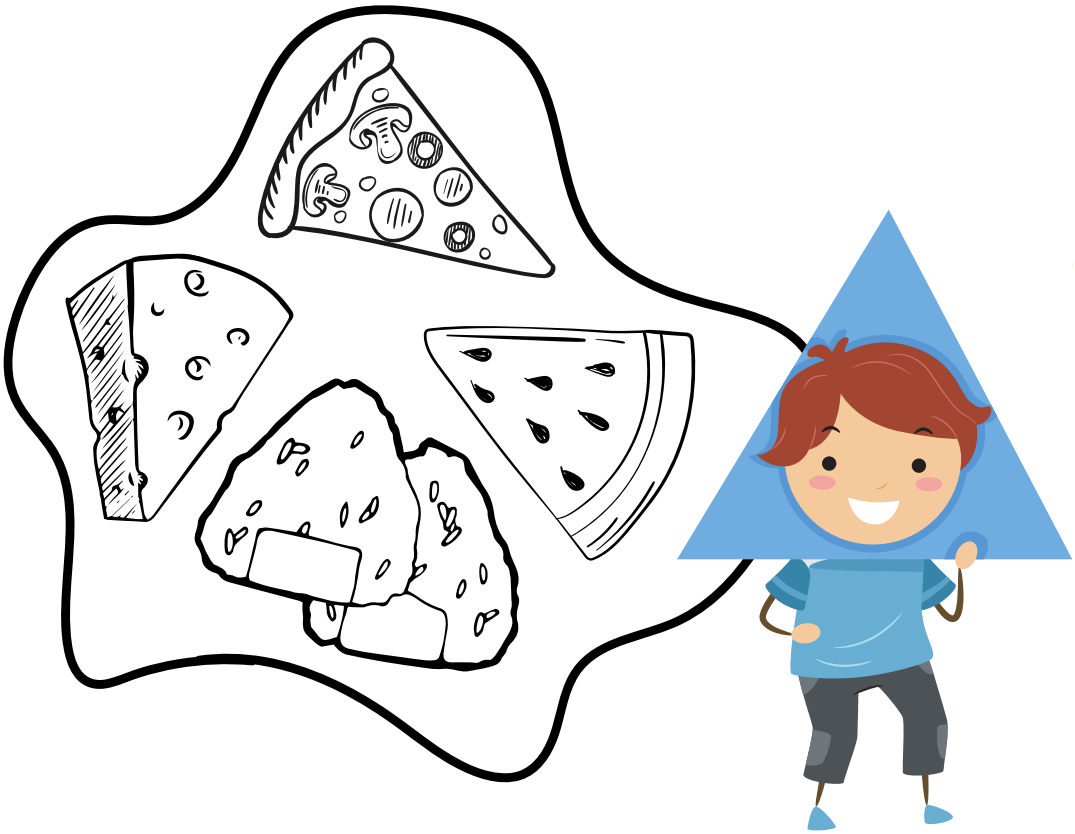

PINTE

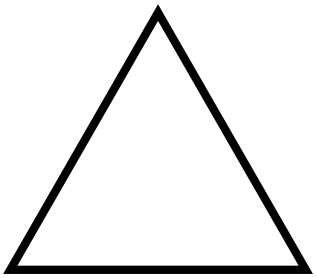

CUBRA

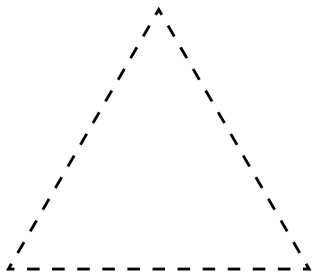

DESENHE

CANTINHOENSINARVIVIANROSA.COM.BR

NOME: _____ TURMA:_____

PROF: _____

PINTE O

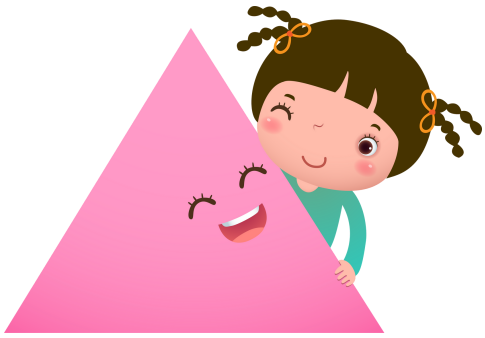

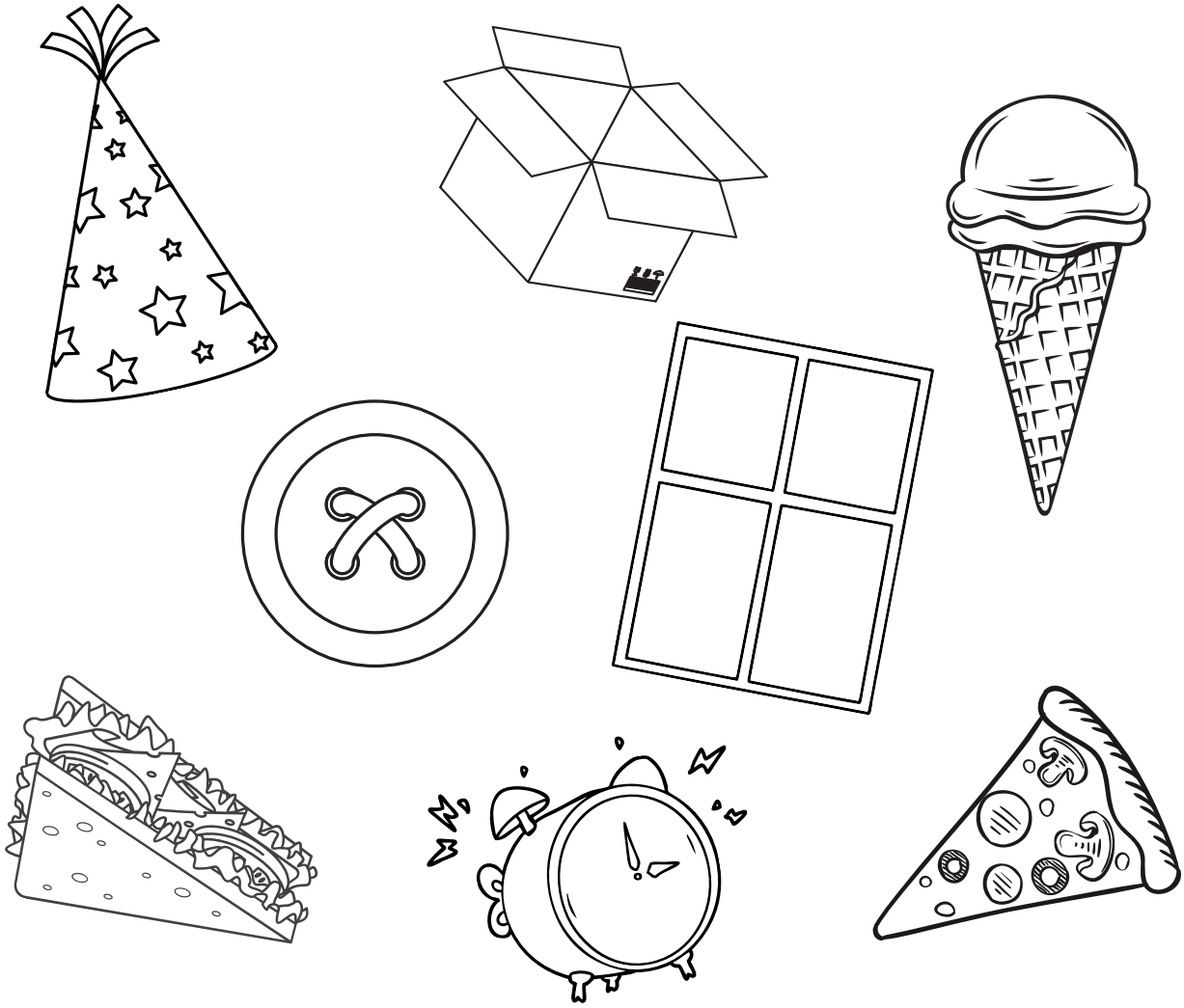

TRIÂNGULO

NOME: _____ TURMA:_____

PROF: _____

RETÂNGULO

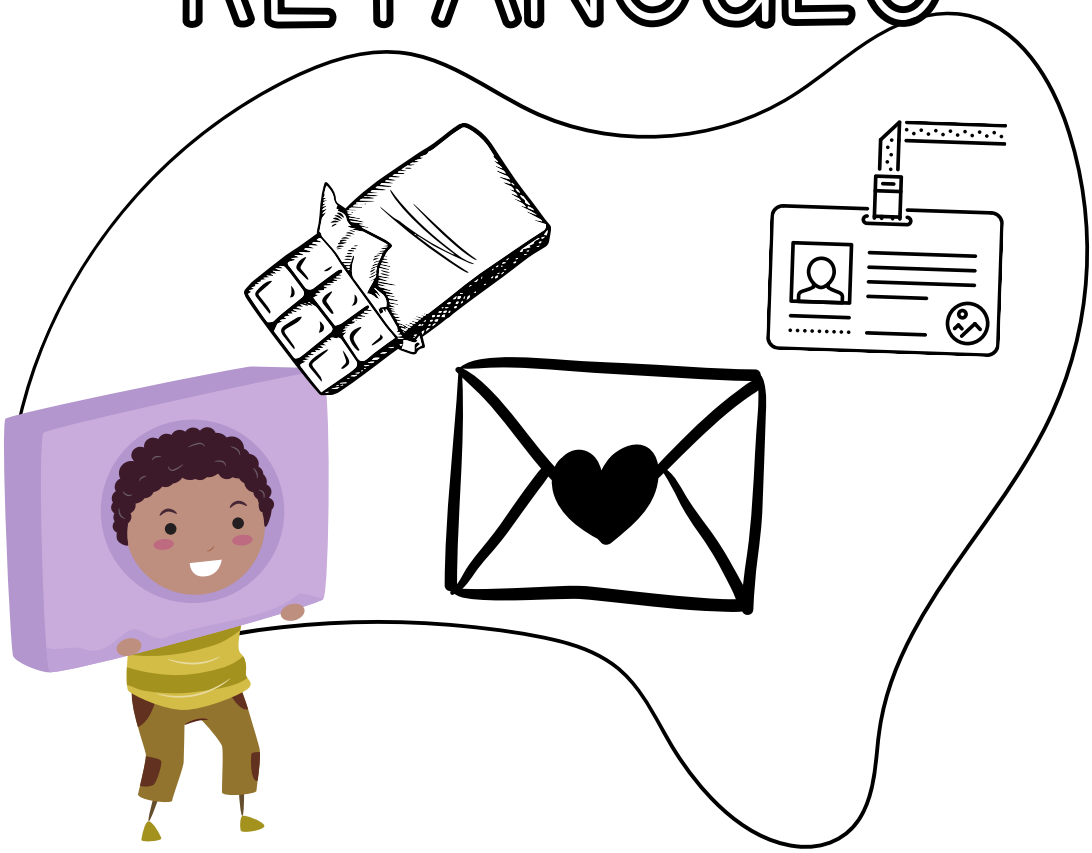

PINTE CUBRA DESENHE

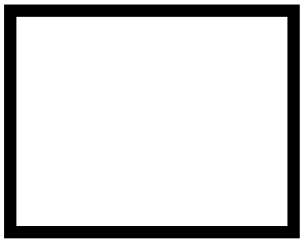

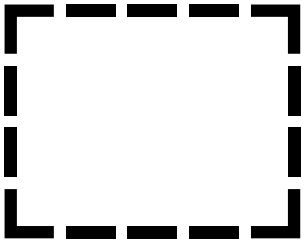

CANTINHOENSINARVIVIANROSA.COM.BR

NOME: _____ TURMA:_____

PROF: _____

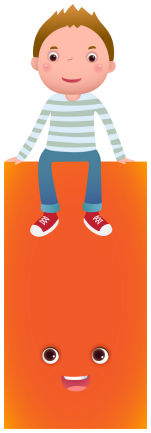

PINTE O

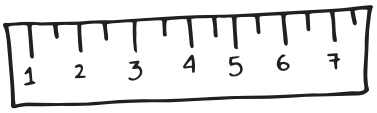

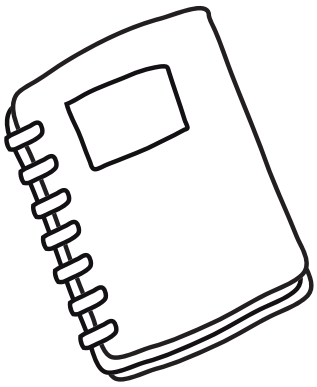

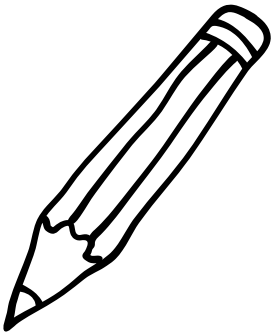

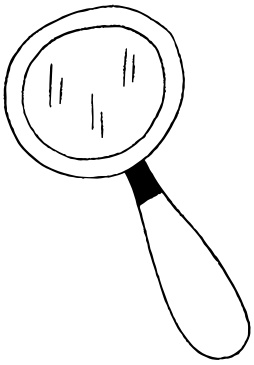

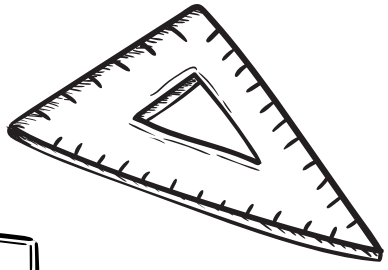

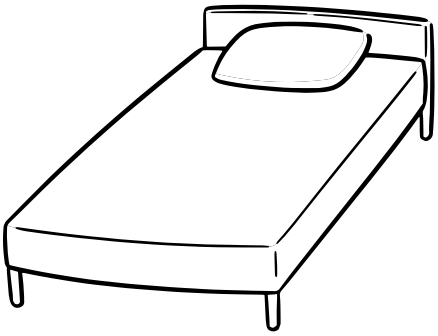

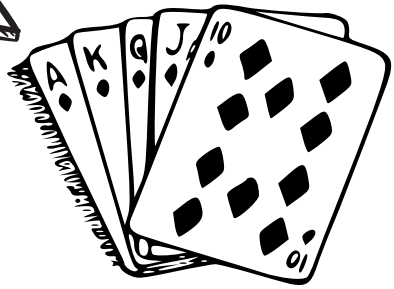

RETÂNGULO

NOME: _____ TURMA:_____

PROF: _____

CÍRCULO

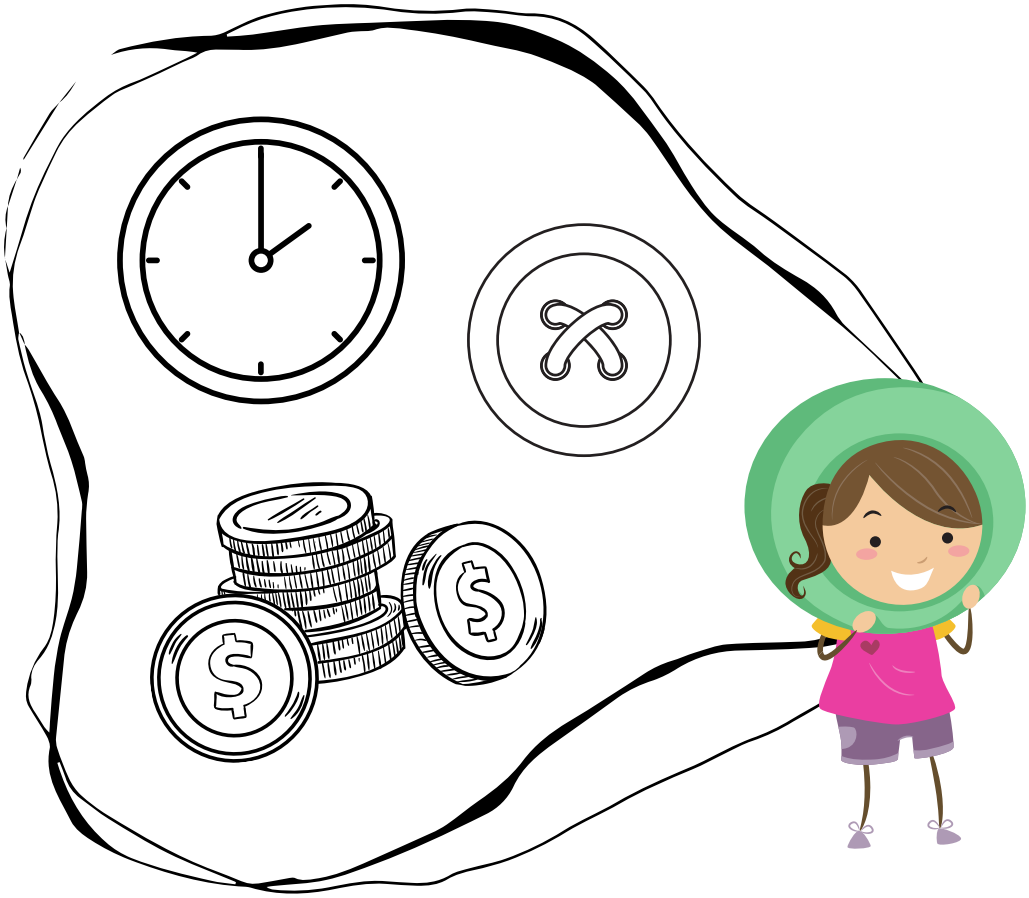

PINTE CUBRA DESENHE

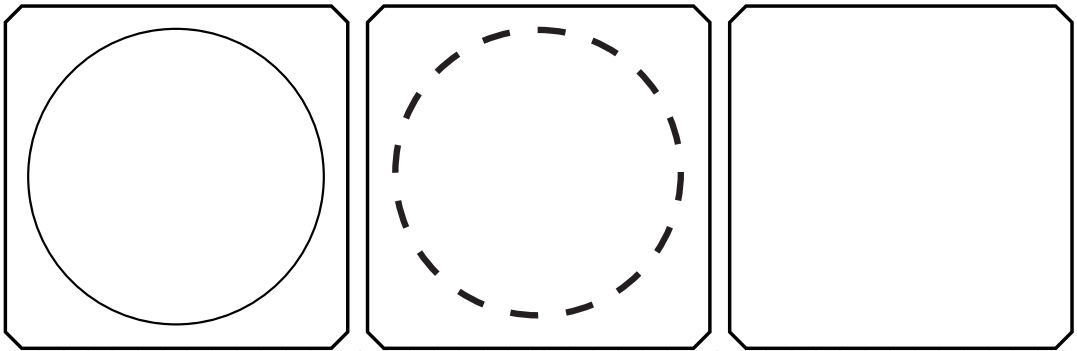

NOME: _____ TURMA:_____

PROF: _____

PINTE O

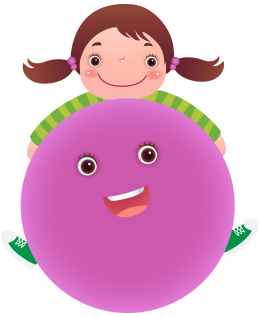

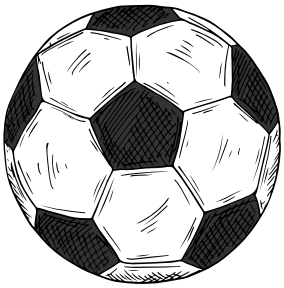

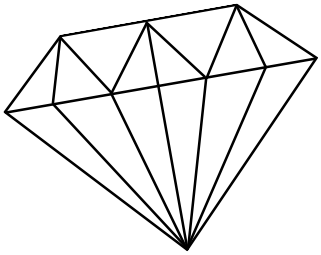

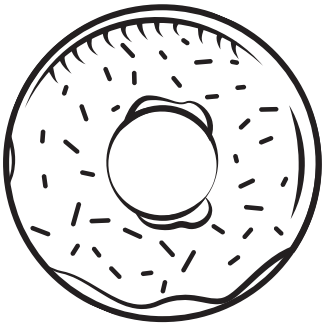

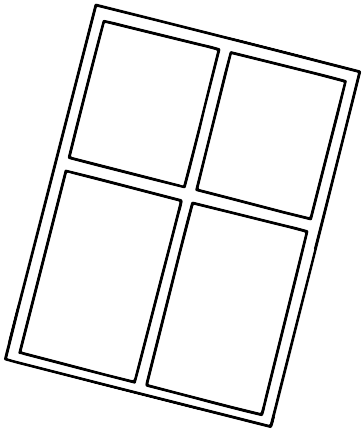

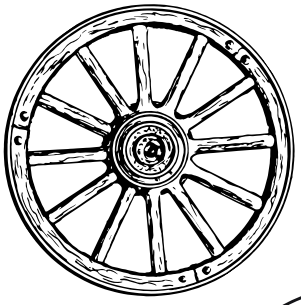

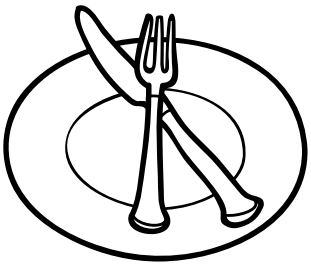

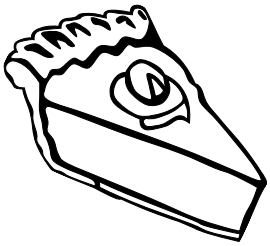

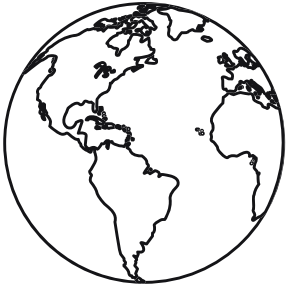

CÍRCULO

QUADRADO

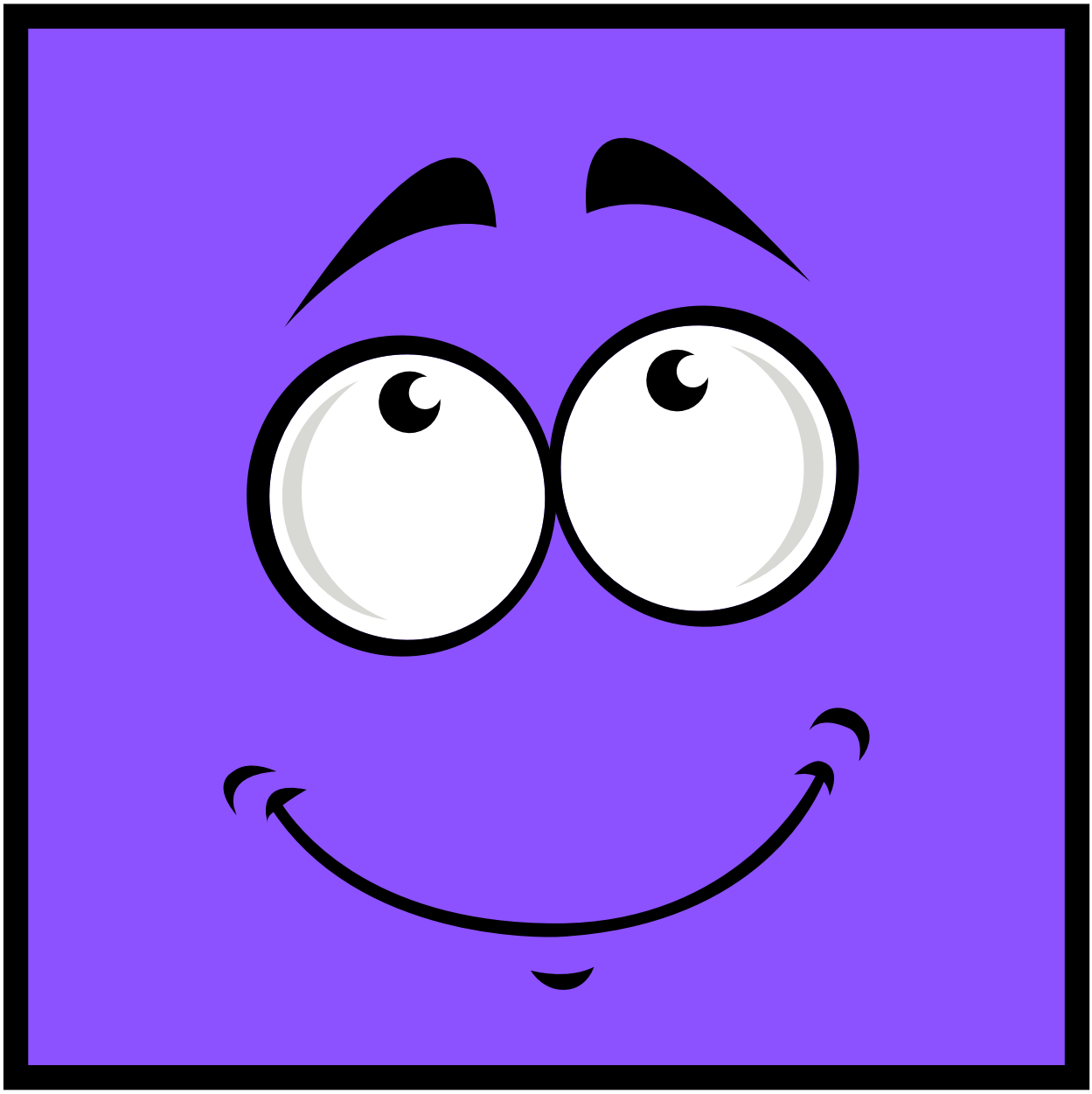

4 LADOS

CÍRCULO

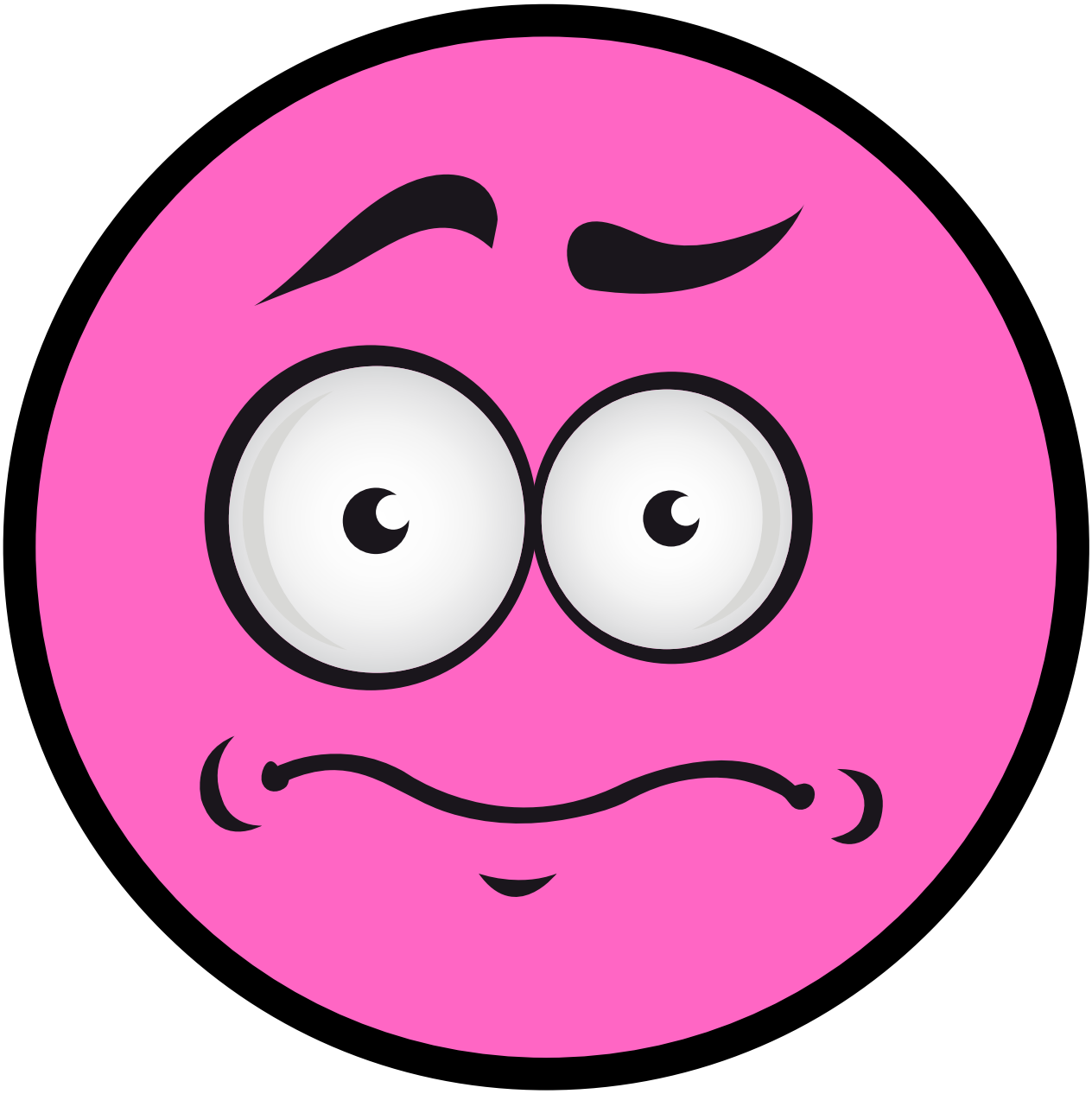

TRIÂNGULO

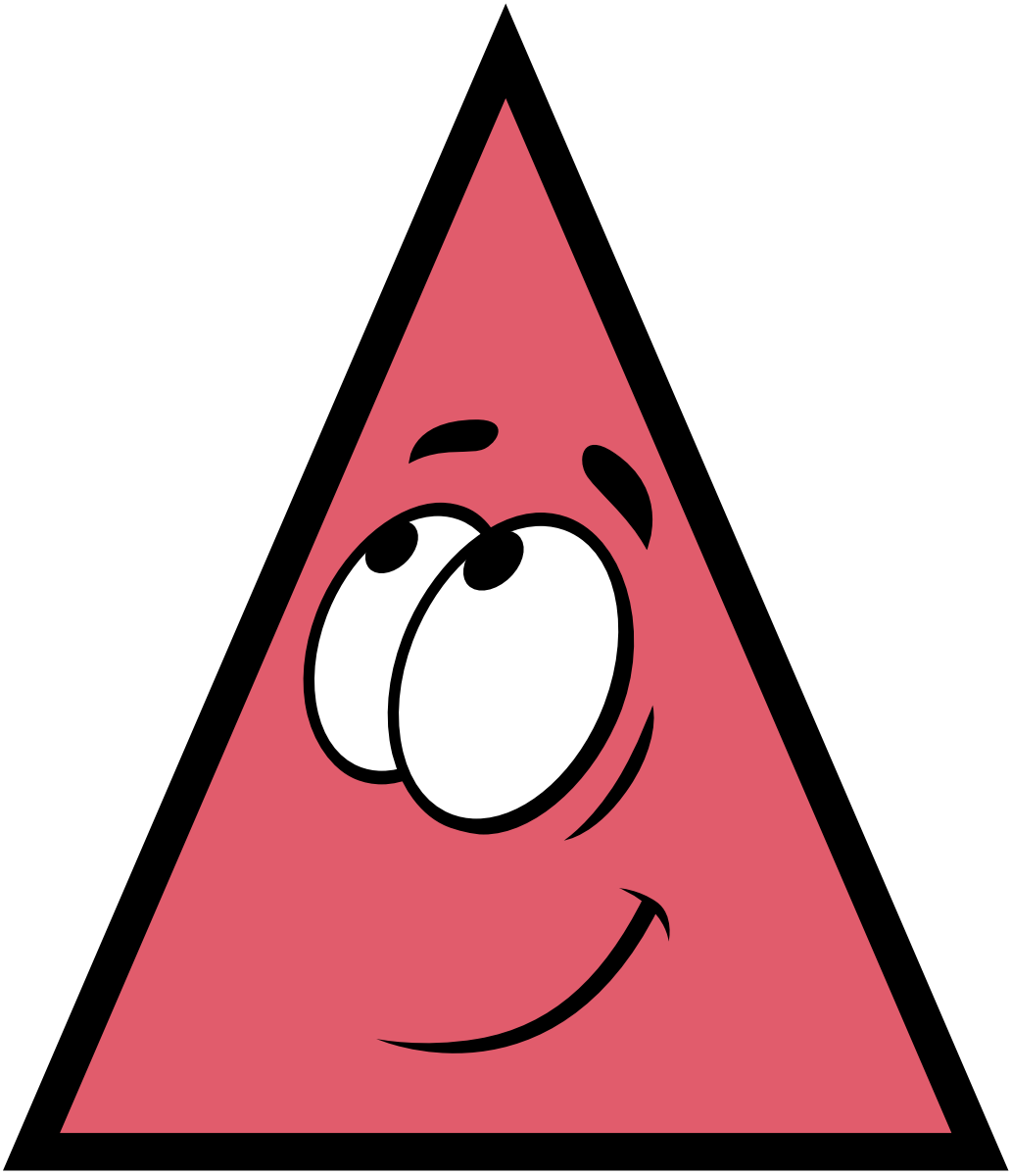

3 LADOS

RETÂNGULO

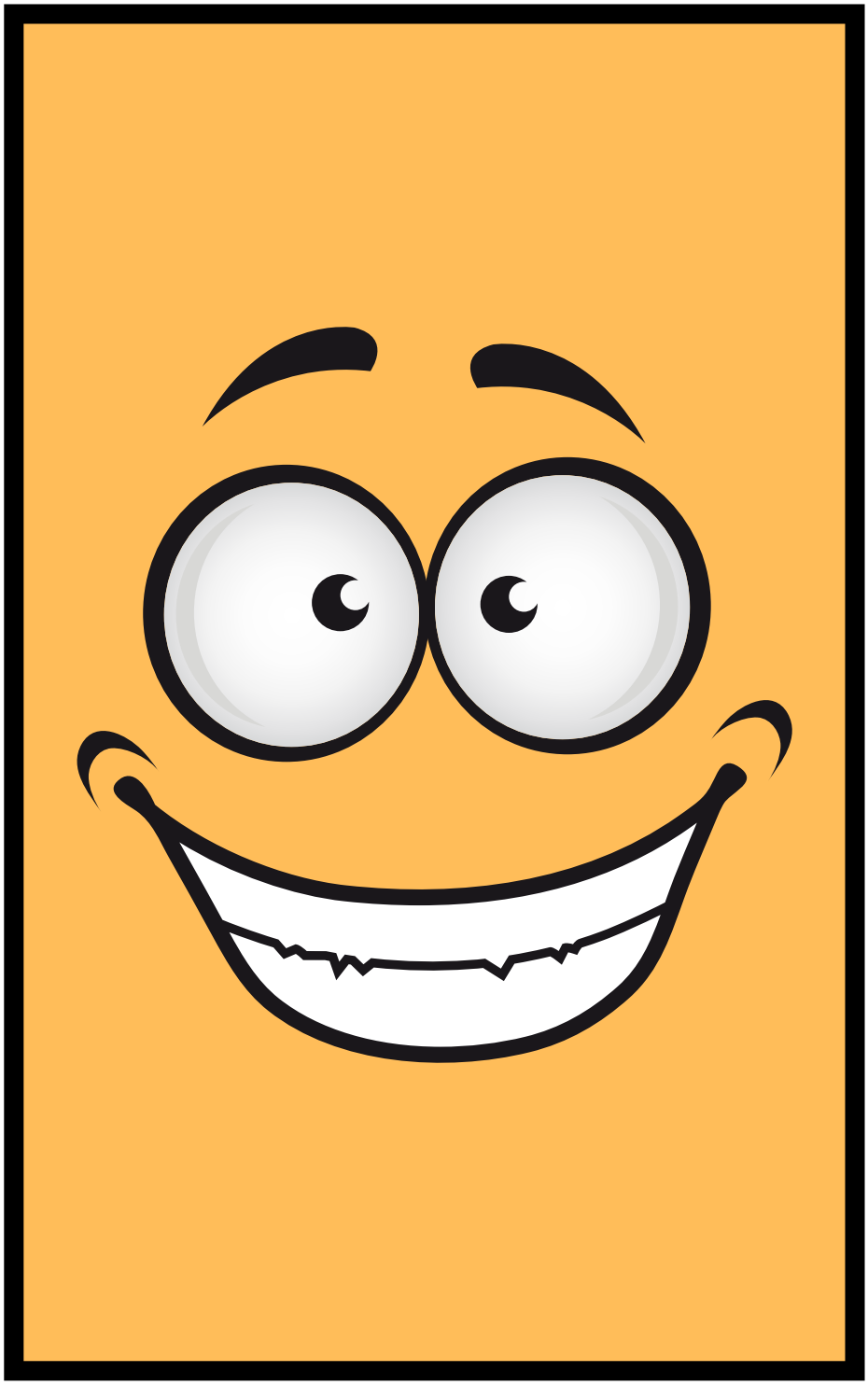

4 LADOS

PENTÁGONO

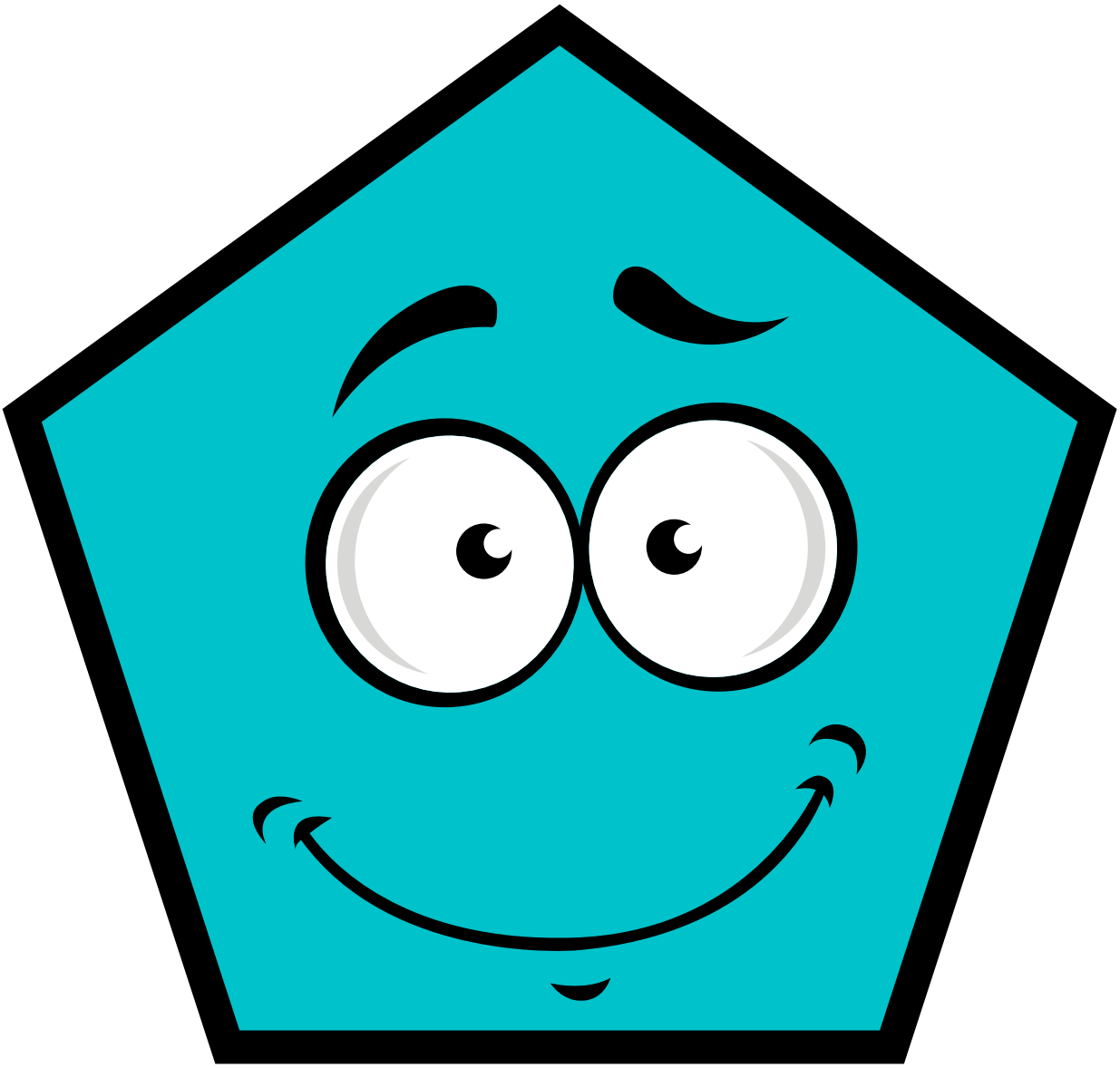

5 LADOS

CANTINHOENSINARVIVIANROSA.COM.BR

HEXÁGONO

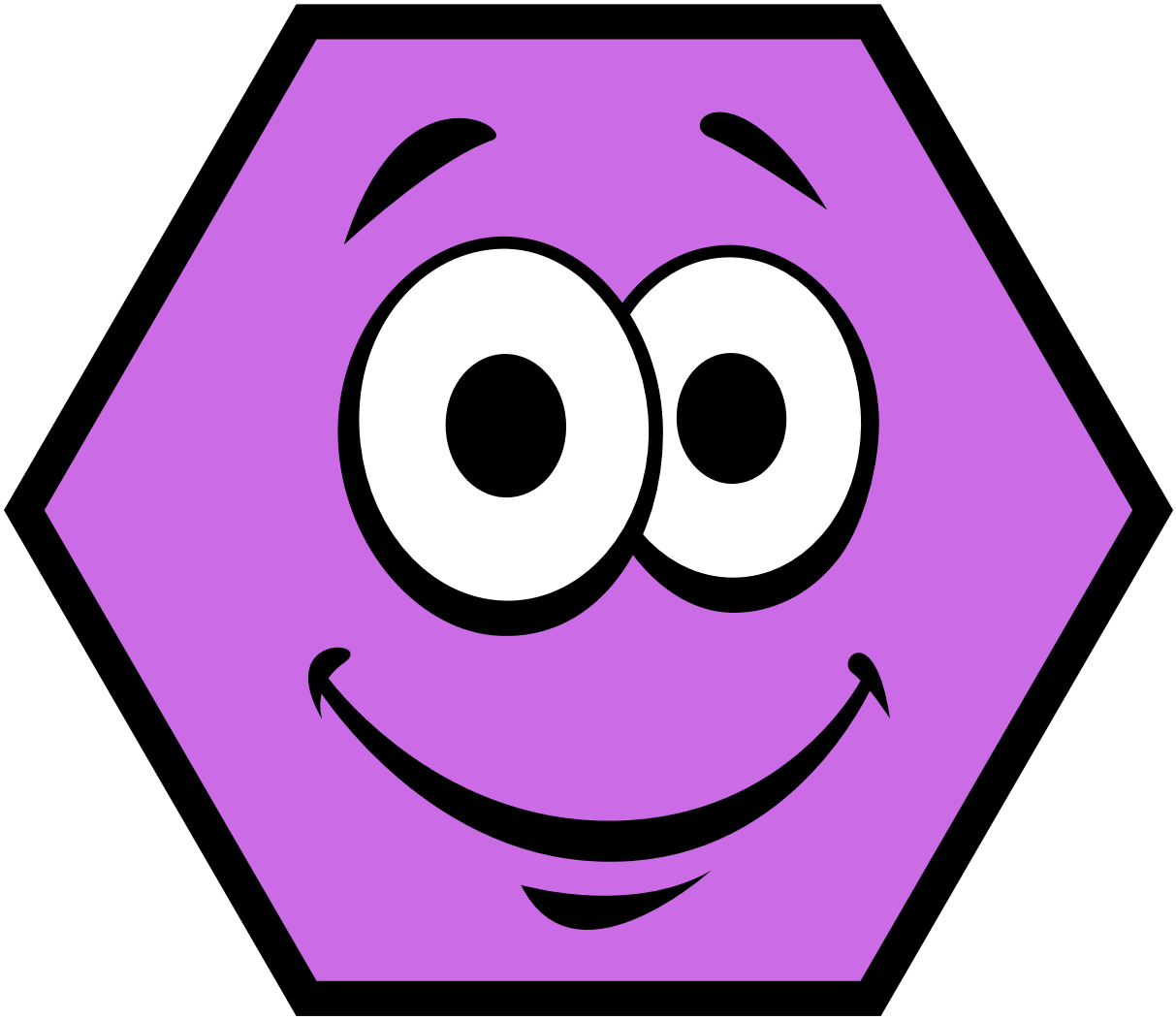

6 LADOS

HEPTÁGONO

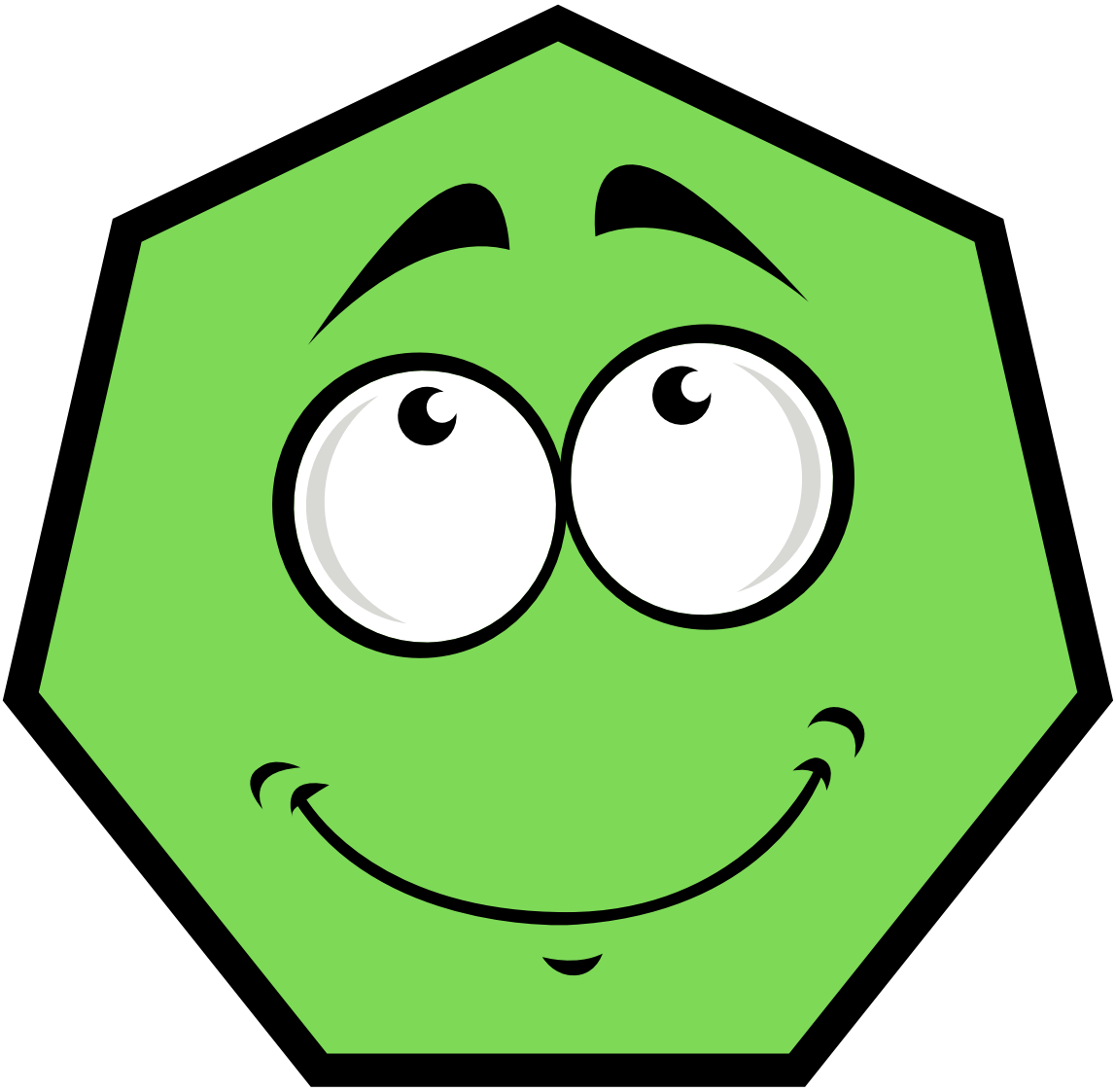

7 LADOS

OCTÓGONO

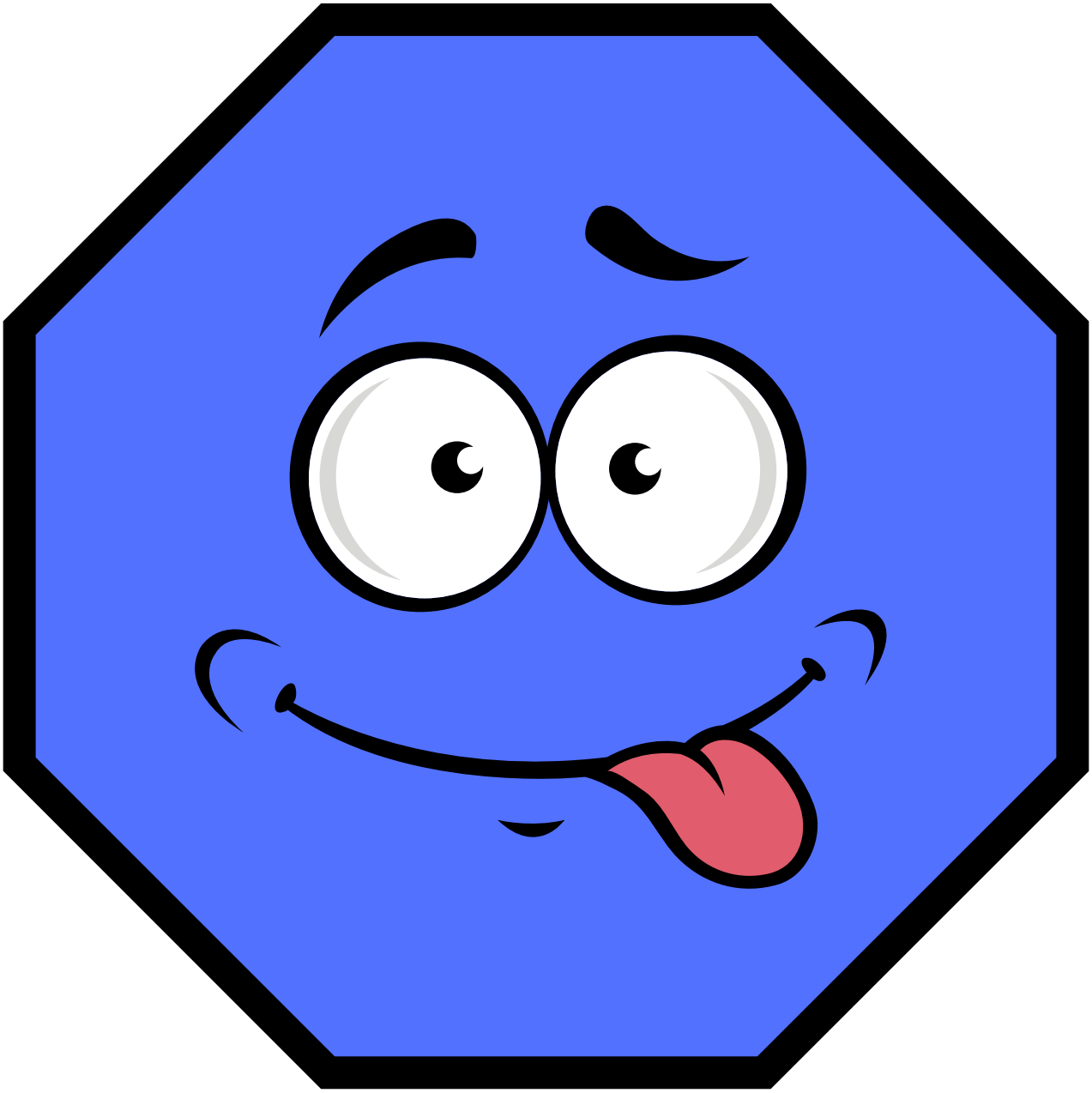

8 LADOS

DECÁGONO

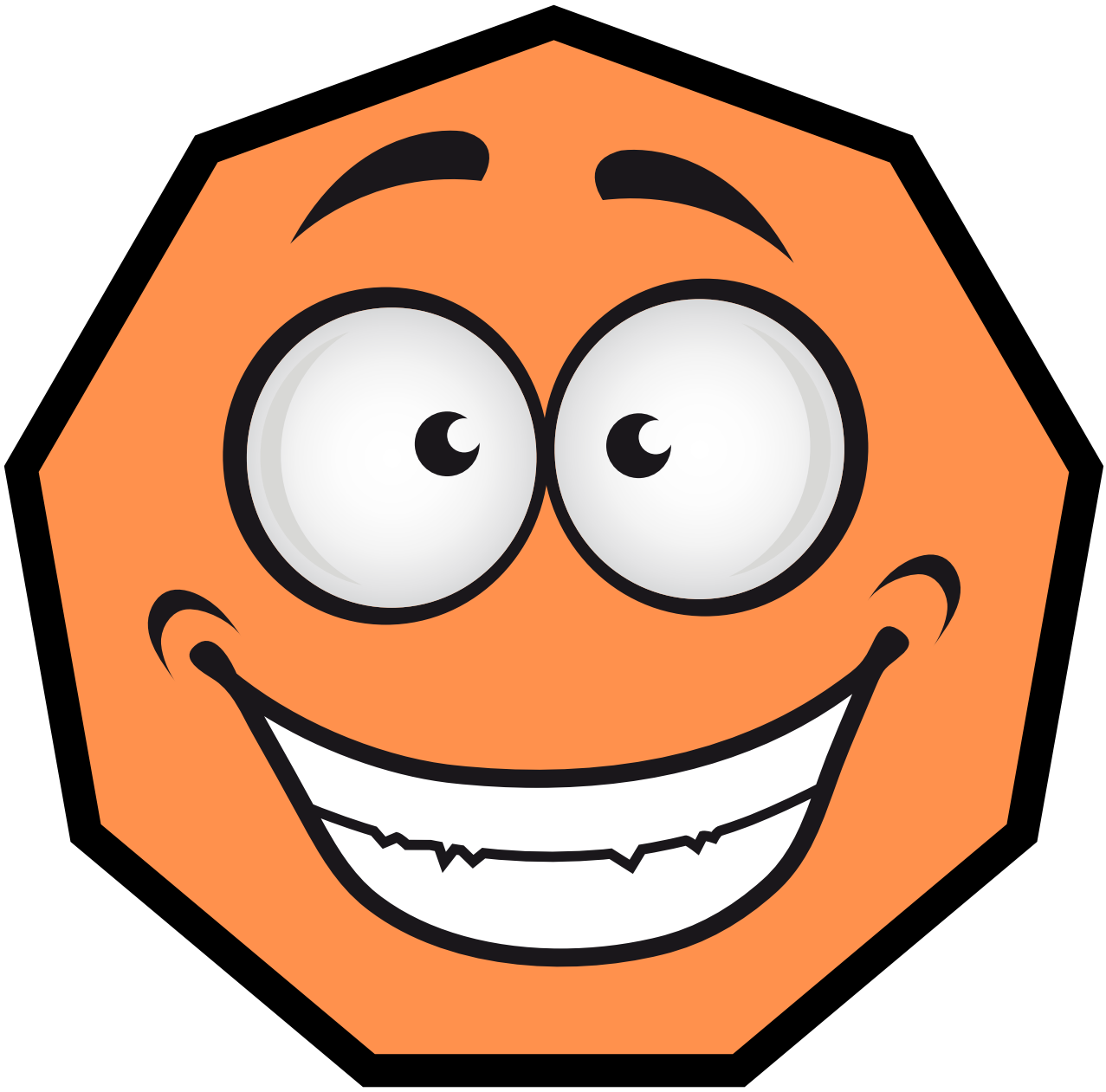

10 LADOS

CANTINHOENSINARVIVIANROSA.COM.BR